ELIRAMA SCHOOL

PRACTISE EXERCISE

AGE 6 – 7 SCIENCE DATE:

NAME:

1.

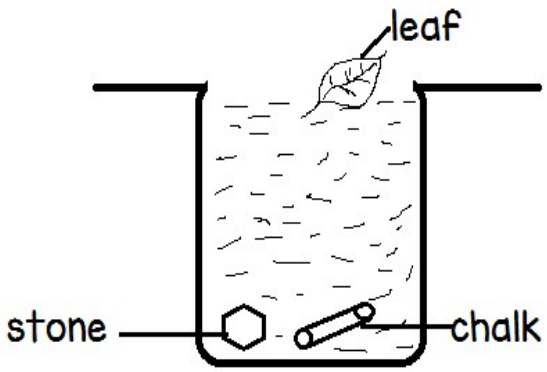

Explain the experiment below

a) A stone can _____ in water.

b) A leaf can _____ in water.

c) A chalk can _____ in water.

2. Leaves are _____ in colour.

3. A _____ lays eggs (cow, hen)

4. A cow gives us _____ (milk, eggs)

5. This is a 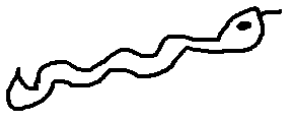 _____ (cat, snake)

6. We sleep on a _____.

7. I am in _____ class.

8. Name two domestic animals

_____ _____

ELIRAMA SCHOOL

PRACTISE EXERCISE

AGE 6 – 7 SCIENCE DATE:

NAME:

9.

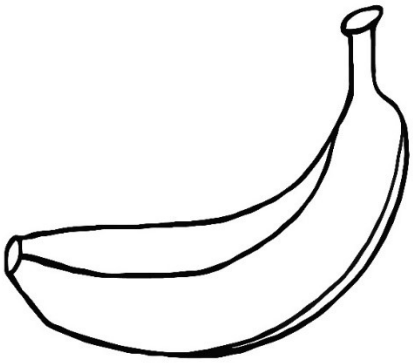

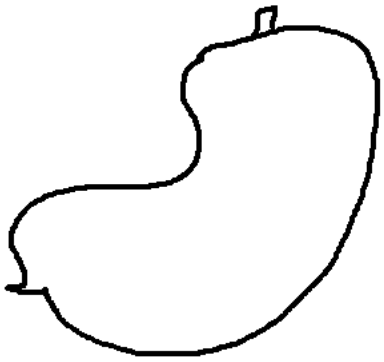

Name the fruits we eat

---------- ----------

(mango, banana)

10.

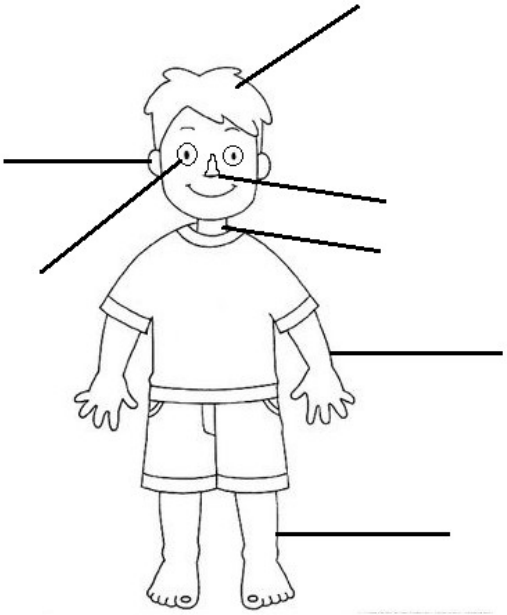

Name the body parts

(neck, leg, nose, eye, ear, hand, head)